Name: Date:

Count & Mark

Count the objects in each box
and mark the correct number

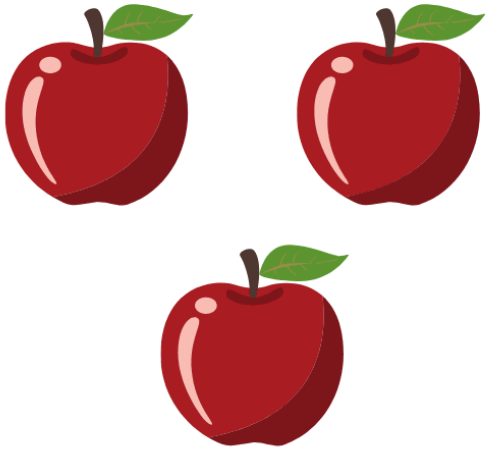

4 1 3 2

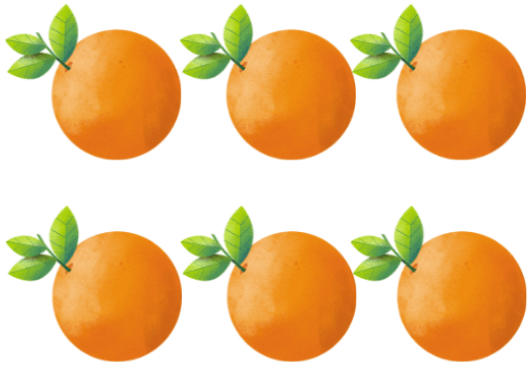

2 3 6 7

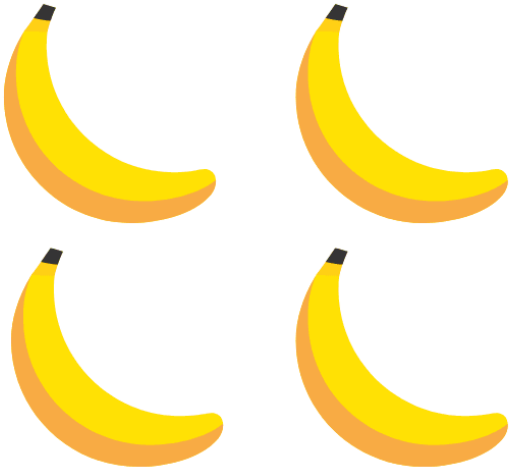

2 1 5 4

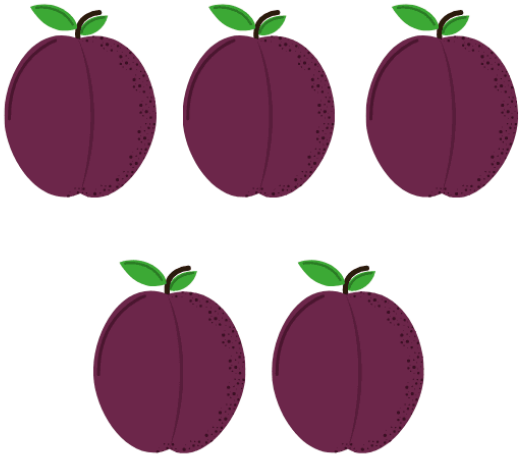

5 7 4 3

worksheetsHERE.com